S1 Homework 32

1 Calculate:-
   a) 50% of £17.00
   b) 25% of 680 pigs
   c) 10% of 16·7 tonnes
   d) 75% of 3664 people

2 Write down the number which is:-
   a) 10 less than −3
   b) 10 more than − 6
   c) 20 less than 6
   d) 20 more than −54

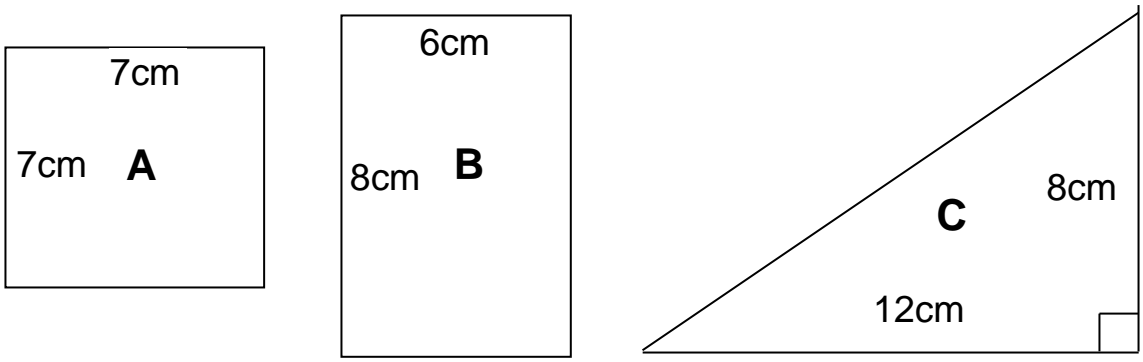

3 Which of these shapes has the largest area?

4 The ratio of cows to sheep on a farm in 2:5. If there are 150 sheep, how many cows are there on the farm?

5 Calculate the area of the shapes below: -

a)

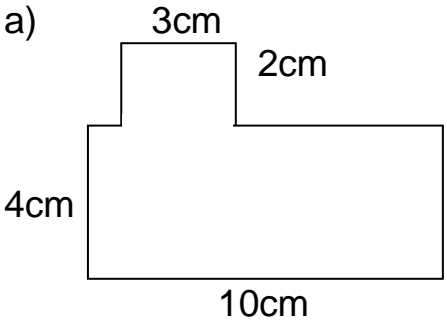

b)

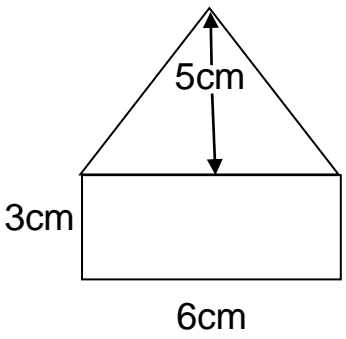

[Junior Kangaroo 2016 Q5] What is 10% of 30% of 50% of 7000?